All About Number 6
Number Formation Activity

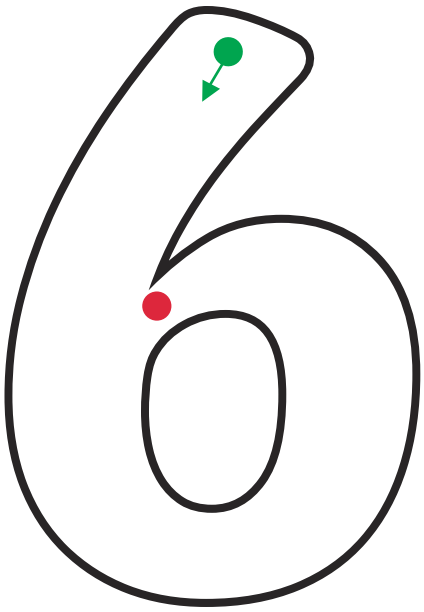

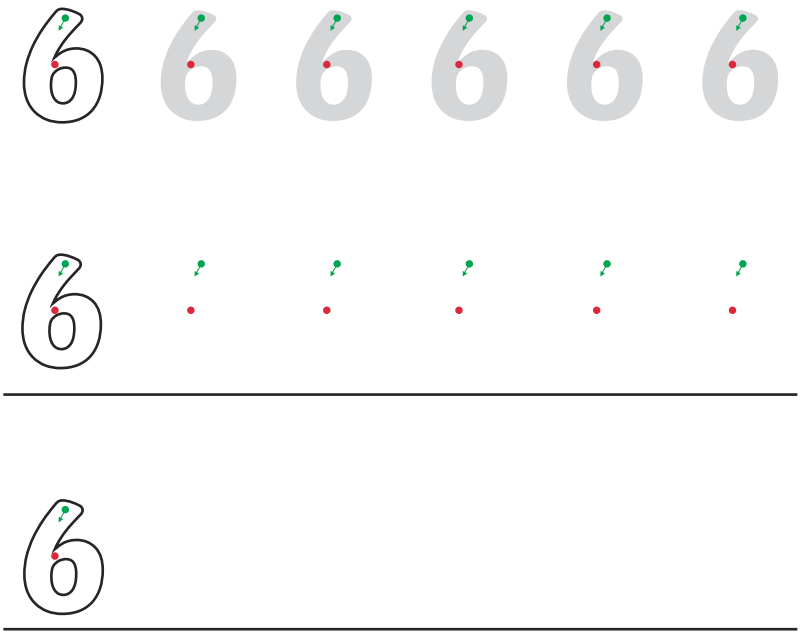

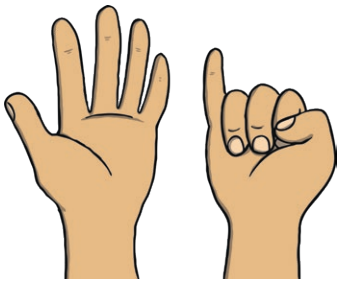

How many fingers are being shown?

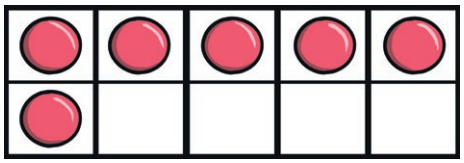

How many counters are in the ten-frame?

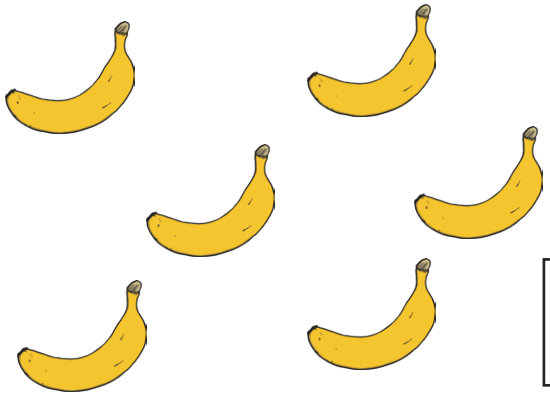

How many bananas are there?

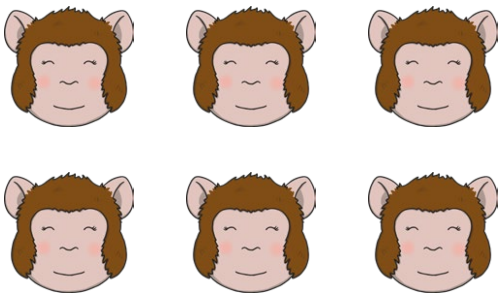

How many monkeys can you see?